Announcements

- CBTF Quiz 7 next week
- 3D rigid body problems: PL HW10

- Upcoming deadlines:
- Friday (12/1)
  - WA #4
- Saturday (12/2)
  - ME HW25

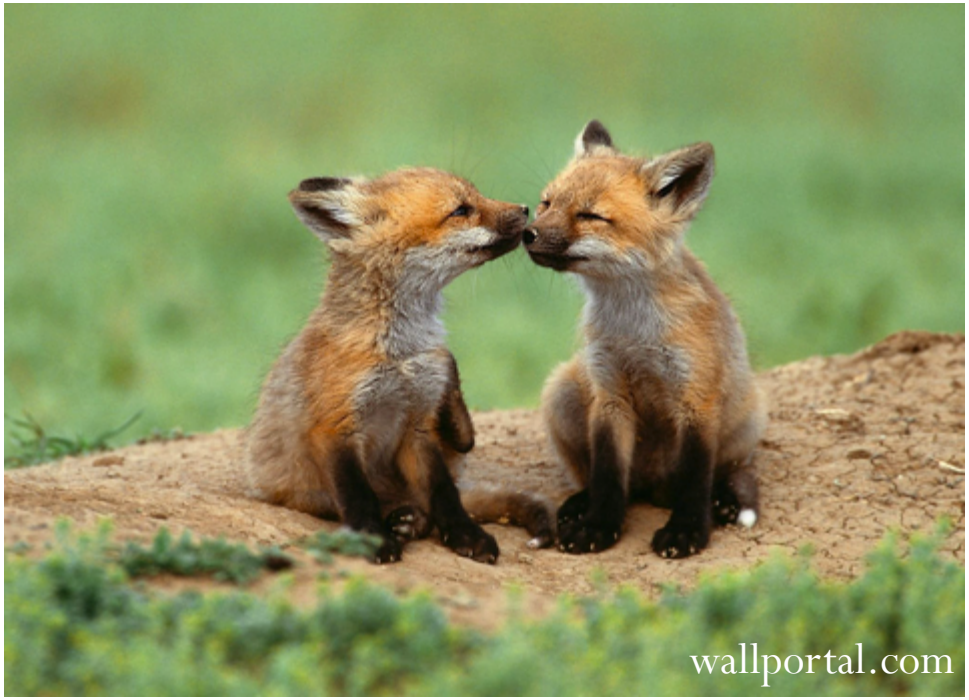

Chapter 5 Part II – 3-D Rigid Body

Equilibrium of a rigid body

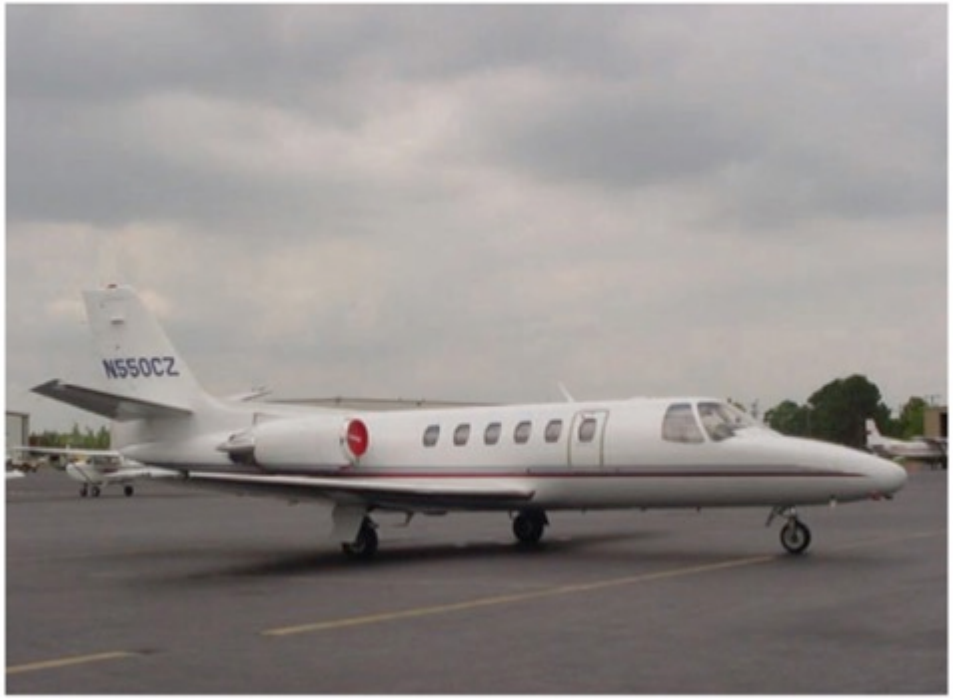

Now we add the z-axis to the coordinate system!

What are the possible movements for a 3-D body?

TABLE 5–2 Supports for Rigid Bodies Subjected to Three-Dimensional Force Systems

Types of Connection	Reaction	Number of Unknowns
(1) 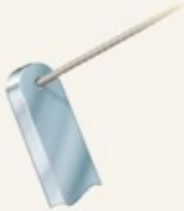 cable	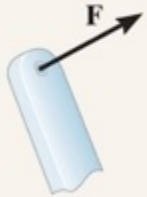	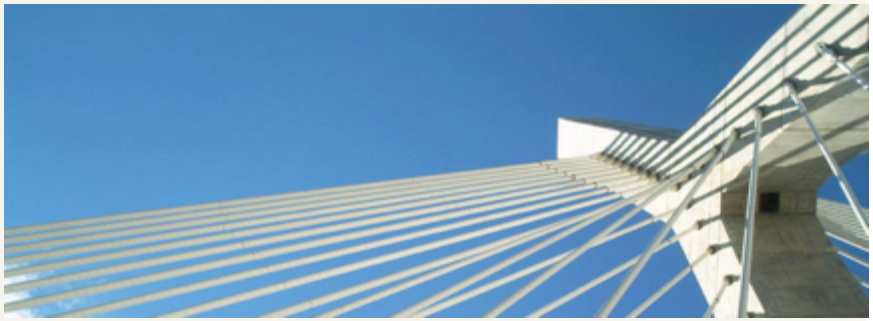
(2) 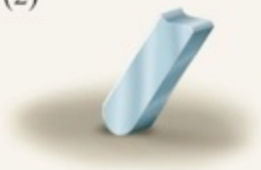 smooth surface support	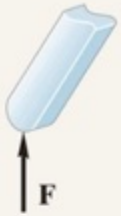	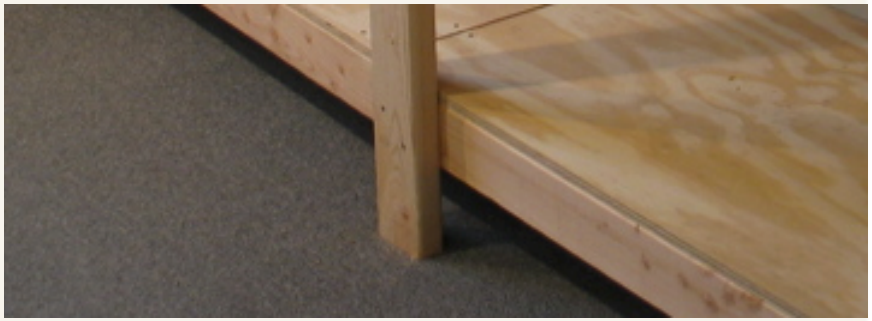
(3) 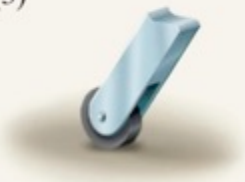 roller	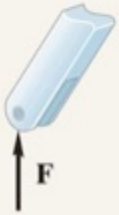	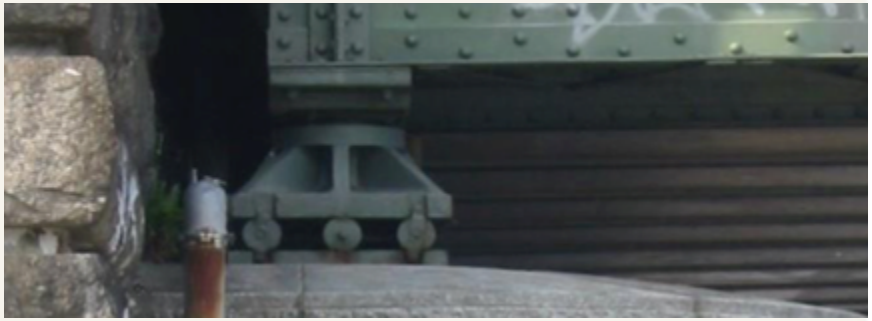

TABLE 5–2 Supports for Rigid Bodies Subjected to Three-Dimensional Force Systems

Types of Connection	Reaction	Number of Unknowns
(4) 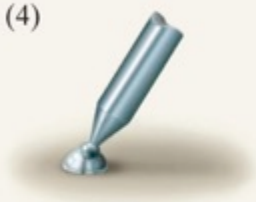 ball and socket	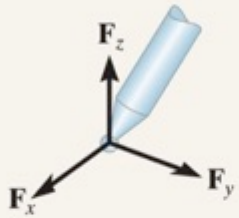	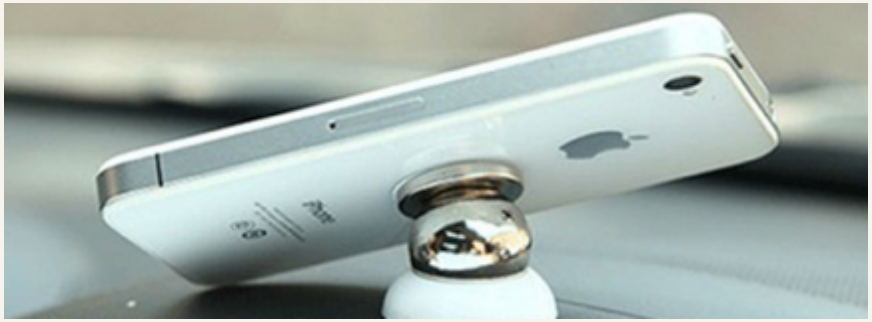
(5) 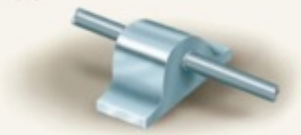 single journal bearing	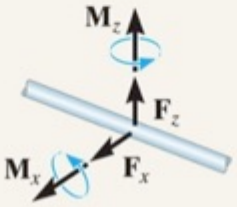	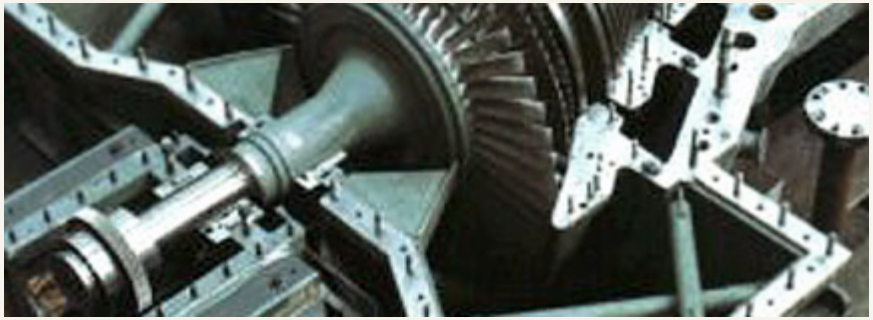

TABLE 5–2 Continued

Types of Connection	Reaction	Number of Unknowns
(6) 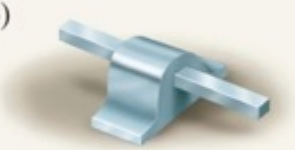 single journal bearing with square shaft	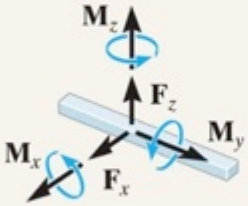	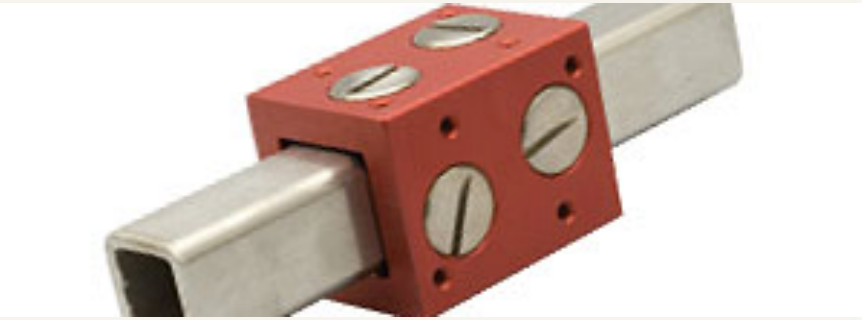
(7) 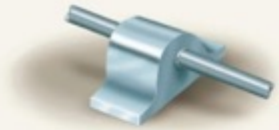 single thrust bearing	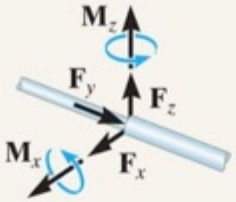	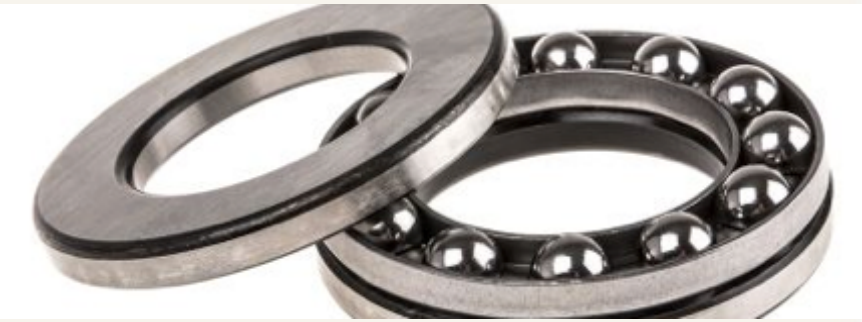
(8) 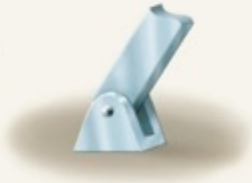 single smooth pin	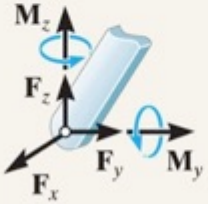	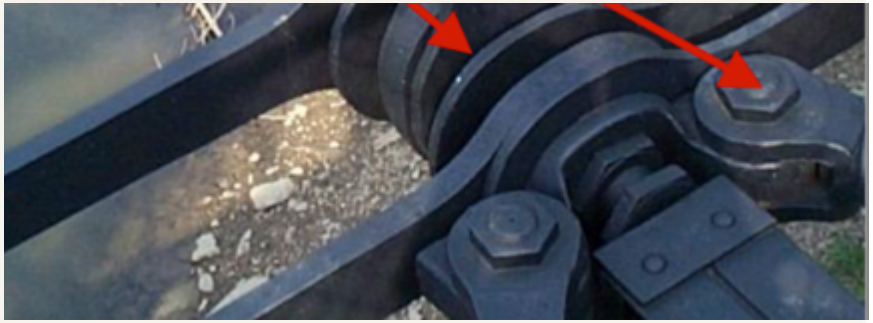

TABLE 5–2 Continued

Types of Connection	Reaction	Number of Unknowns
(9) 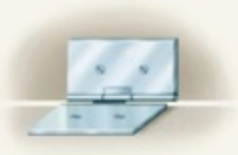 single hinge	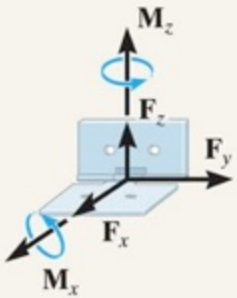	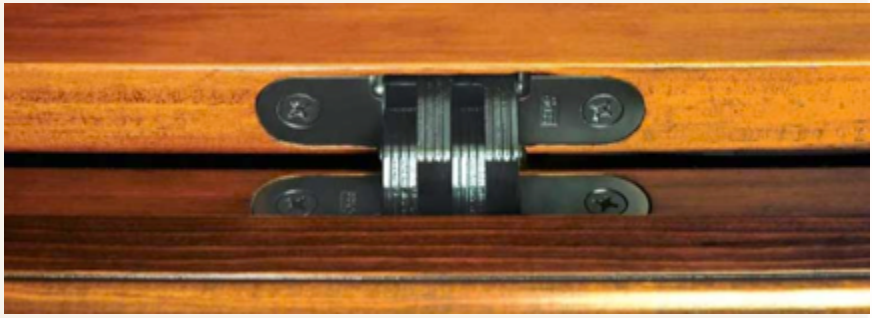
(10) 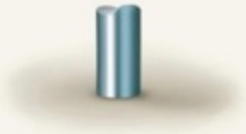 fixed support	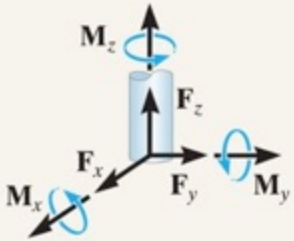	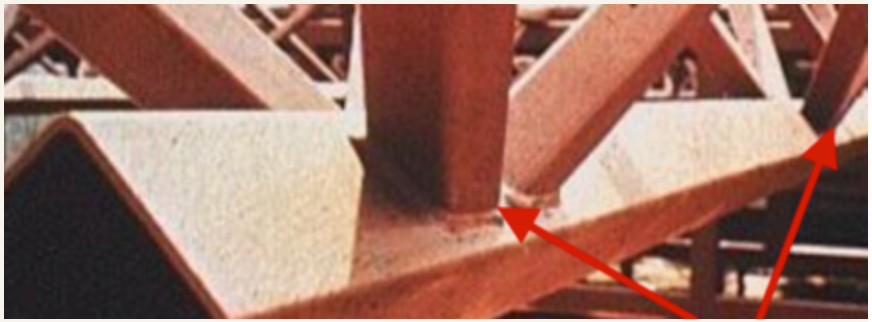

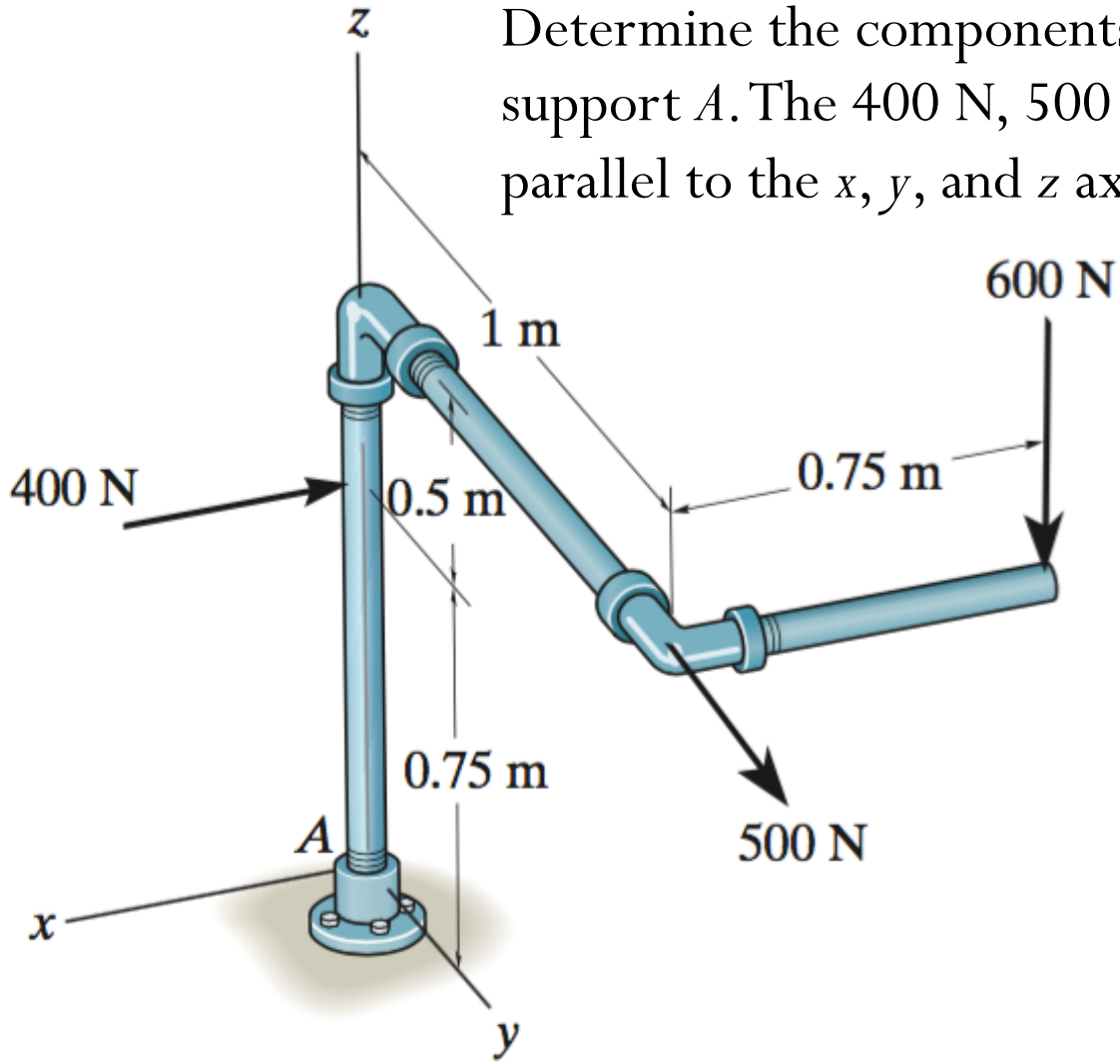

Determine the components of reaction at the fixed support A. The 400 N, 500 N, and 600 N forces are parallel to the x, y, and z axes, respectively.

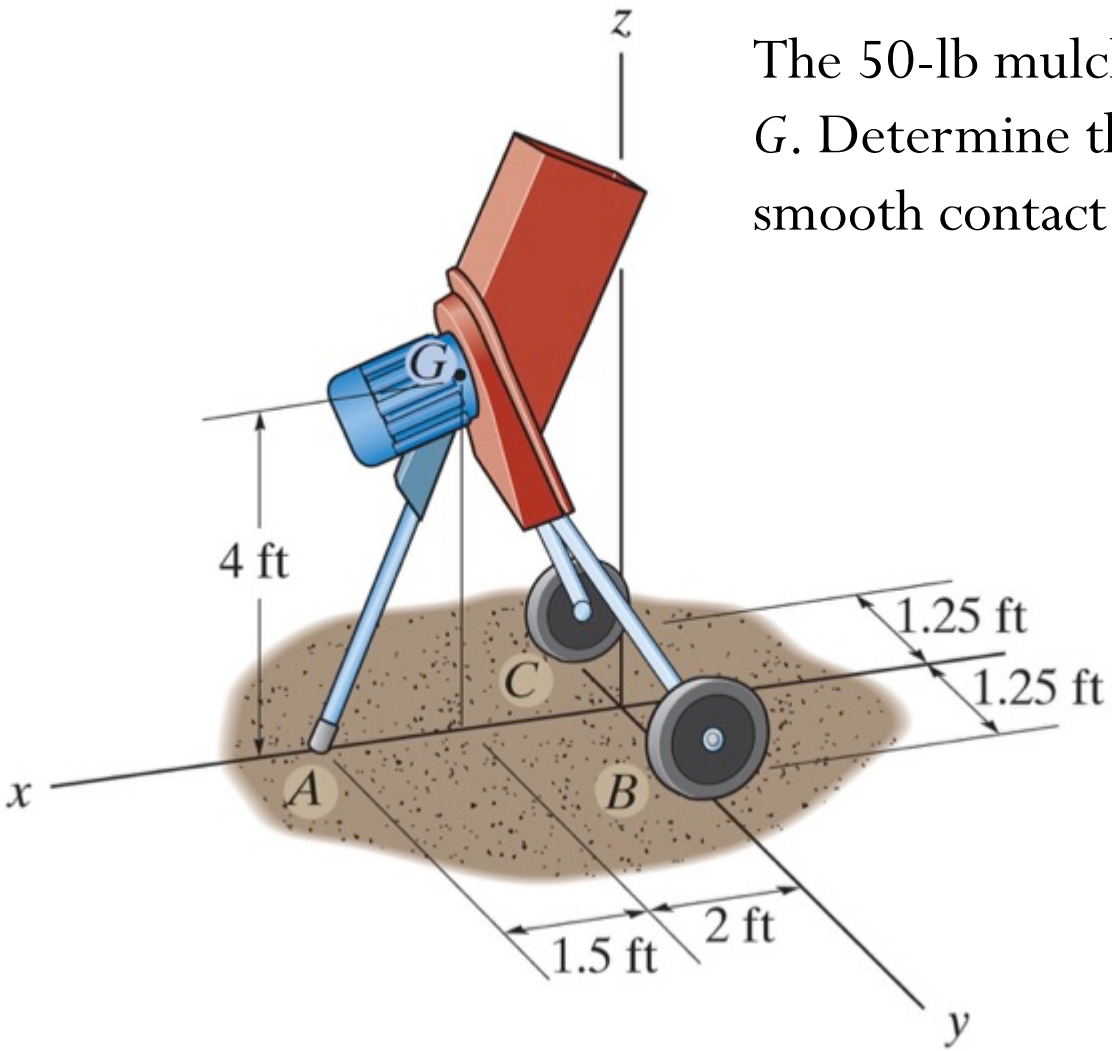

The 50-lb mulching has a center of gravity at G. Determine the vertical reactions at the smooth contact point A.

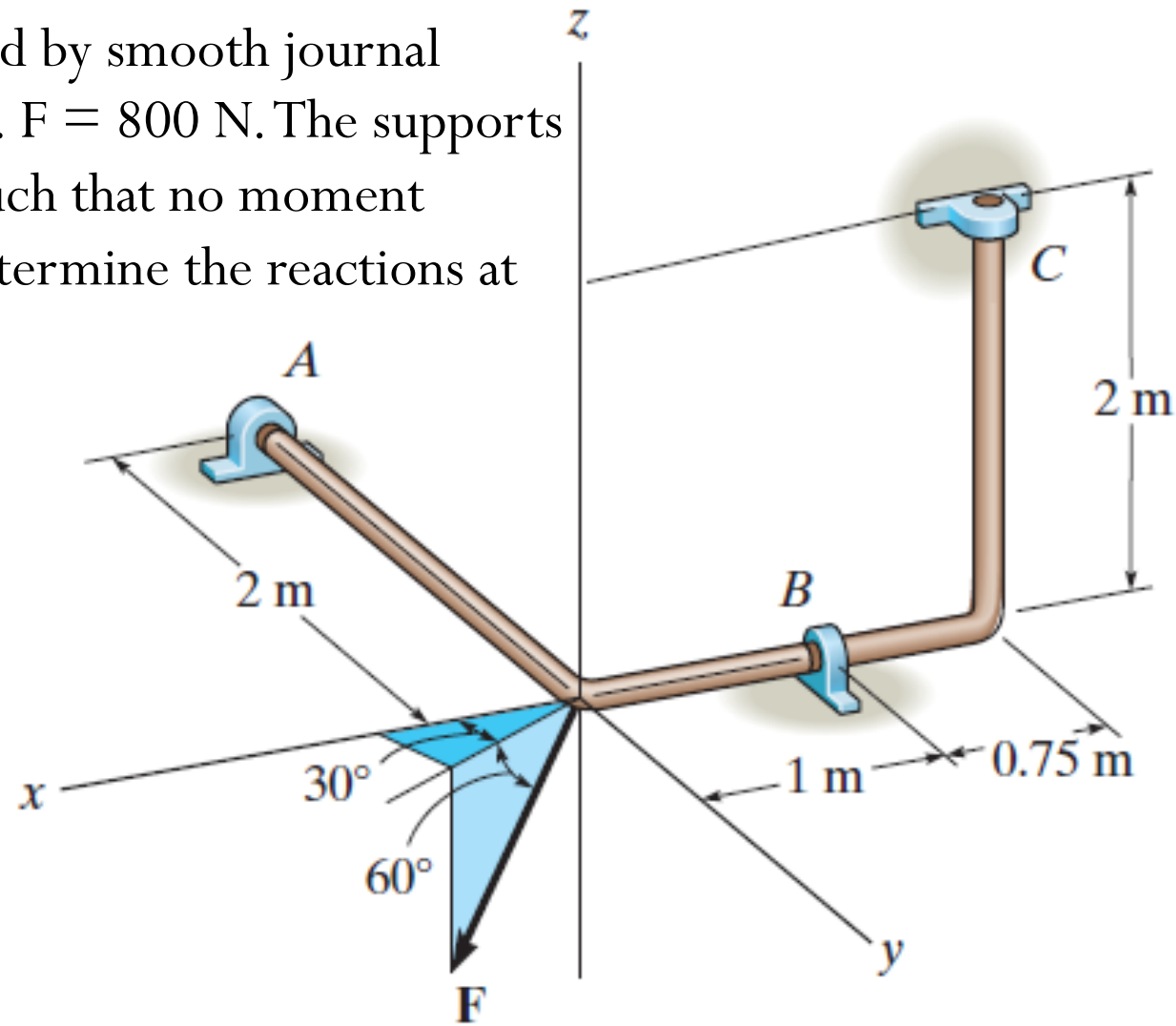

A bent rod is supported by smooth journal bearings at A, B, and C. F = 800 N. The supports are properly aligned such that no moment support is present. Determine the reactions at support C.