The Relaxation Oscillator

Outline

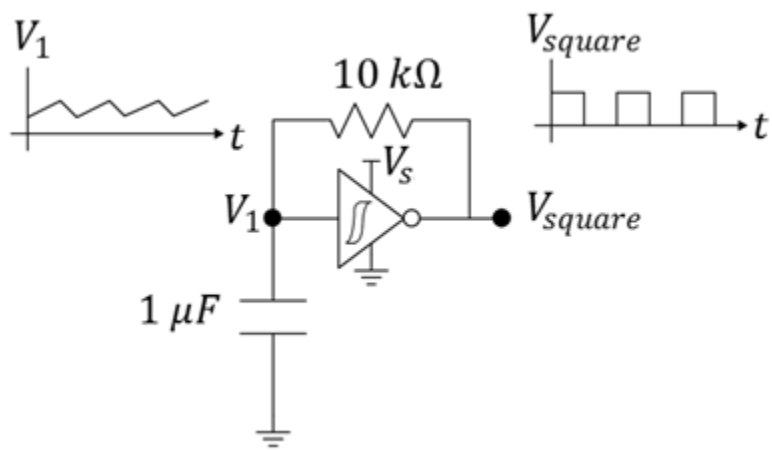

***Figure 1**: The relaxation oscillator.*

Earlier, we constructed a simple three-element oscillator using a capacitor, resistor, and a Schmitt trigger inverter. It is a feedback system: the binary output of the inverter is at either the ground reference of 0 volts or at the supply voltage of 5 volts, causing the capacitor at the input to discharge or charge, respectively. The path for charging or discharging the capacitor is provided by a resistor, the value of which can be changed to alter the rate of the two events and, thereby, alter the operating frequency of the oscillator itself. In this module, we will generate circuit models for the charging and discharging events, separately, and present time-domain expressions for the voltage across the capacitor to solve for the frequency of oscillation. The models will provide you with a deeper understanding of feedback loops as you learn about relaxation-oscillator analysis.

Prerequisites

- The experience of the construction of a simple low-power oscillator circuit.
- Familiarity with diode circuits.
- Some limited exposure to algebra and calculus.

From Wikipedia: *[…] a **relaxation oscillator** is a nonlinear electronic oscillator that produces a non-sinusoidal output signal, such as a triangle or a square wave.*

Our low-power oscillator from an earlier lab of ECE110 uses the non-linear Schmitt trigger (inverter) to produce both a triangular waveform (at the Schmitt trigger input) and a square waveform (at the Schmitt trigger output).

Notes:

Parts Needed

- Inverting Schmitt trigger (CD40106 or similar)
- Potentiomter (2 kOhm or larger)
- Capacitor ($10\ \mu F$, substitution okay)
- Resistor ($100\ k\Omega$, substitution okay)
- Battery or other power source and breadboard.
- Oscilloscope

Learning Objectives

- To use circuit models to reduce a challenging problem to one that can be solved using basic circuit analysis. See Figure 6.
- To apply capacitor charging and discharging formulas to the relaxation oscillator and estimate oscillatory frequency.
- To compare experimental data to theoretical predictions and hypothesize on the causes of any differences.

Explore Related Materials

The oscillator produces a square wave output, but the voltage across the capacitor at its input is a nearly triangular pulse. To extract it for use (to drive a circuit that needs a triangular waveform) the voltage V_1 must be protected by a "buffer." We have an exercise available for this activity.

Derivation of Oscillator Frequency

Schmitt Trigger Parameters

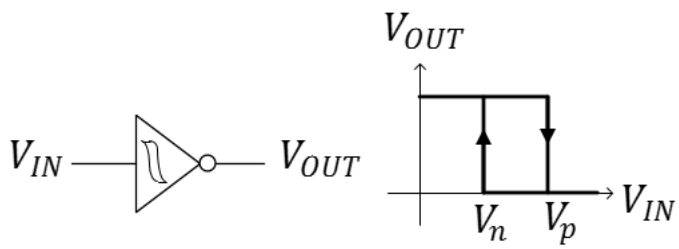

***Figure 2**: The input/output relationship of the Schmitt trigger from Texas Instruments, the TI 40106.*

To understand the operation of the oscillator, we first need to understand the operation of the Schmitt trigger inverter. Find the datasheet for the CD40106 Schmitt Trigger Inverter. The datasheet will describe a hysteresis (a form of memory) within the device where the input/output relationship for changing input values will depend on the time history of the input. For example, if the input voltage V_{IN} starts at 0 volts (ground) and climbs, the output voltage V_{OUT} will remain high until the input voltage reaches the value V_p as demonstrated in Figure 2. At this point, the output voltage will drop to 0 volts. As the input voltage then falls back below V_p, the output voltage persists in staying low (0 volts) until finally the input falls below a value of V_n. This means that there is not a one-to-one relationship between V_{IN} and V_{OUT} like we are mostly accustomed to in previous math courses. This relationship is graphed in Figure 2. We consider V_p to be the positive-going threshold voltage and V_n to be the negative-going threshold voltage of the Schmitt Trigger.

To find a datasheet, it typically works to enter the part number and the word "datasheet" into a search engine. Example: use Google's search on "**TI CD 40106 datasheet**" to find the datasheet for TI's Schmitt-Trigger Invertor.

Capacitor Charging and Discharging

When a capacitor is charged by a constant (DC) voltage supply of V_{DD}, the time-domain voltage across the capacitor is given as

$$V_1(t) = (V_i - V_{DD})\left(e^{-\frac{t}{RC}}\right) + V_{DD}$$

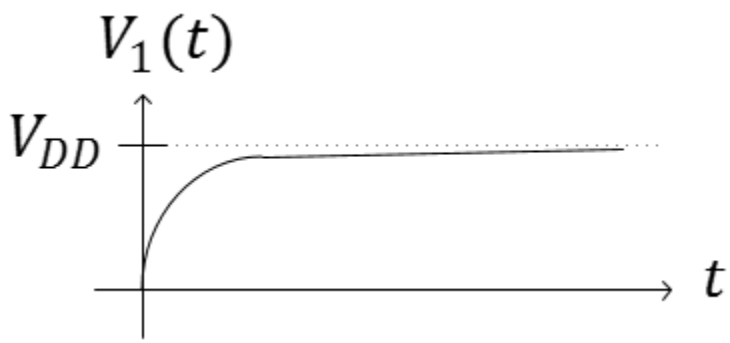

***Figure 3**: The waveform V_1 across a capacitor while charging to V_{DD}.*

where C is the capacitance being charged, V_i is the initial voltage on the capacitor at time $t = 0$, and R is the series resistance within the charging path. We say that the voltage is asymptotically approaching V_{DD}, although most of the charging occurs in a short time span on the order of the product $R\ times\ C$ (often called the time constant). In Figure 3, initial voltage $V_i = 0$ volts.

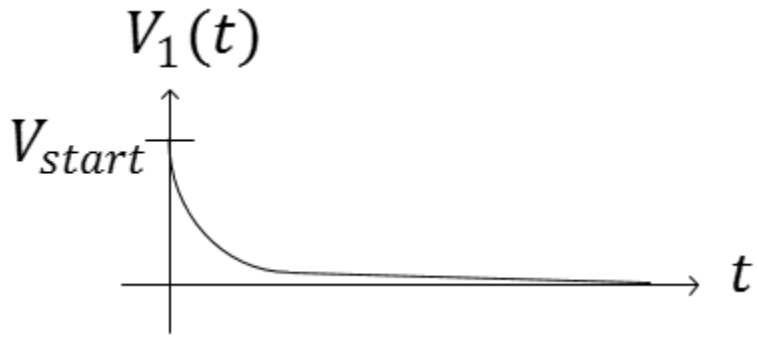

***Figure 4**: The waveform V_1 across a capacitor while discharging to ground voltage.*

When a capacitor is being discharged to ground voltage (0 V), the time-domain voltage across the capacitor is given by

$$V_1(t) = V_{start}e^{-\frac{t}{RC}}$$

Notes:

Equation Reference: ECE210 textbook, page 97, *Analog Signals and Systems* by Kudeki and Munson.

Notes:

where we are assuming the voltage across the capacitor is V_{start} at the beginning of the discharge. As before, the decay of the capacitor to 0 volts follows an asymptotic path with much of the decay occurring in the order of magnitude of RC.

With this understanding, let's investigate what happens during the charging and discharging cycles of the capacitor within our oscillator.

The Relaxation Oscillator

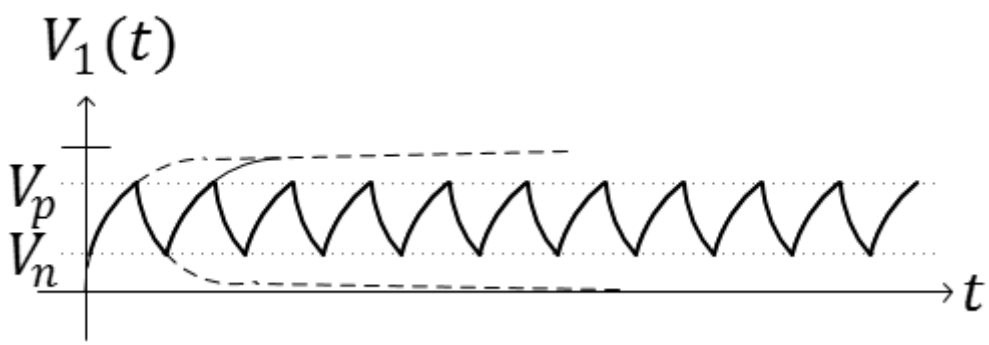

The voltage across the capacitor in our working oscillator charges and discharges as would be expected with any capacitor. The difference lies in the fact that the capacitor is never allowed to fully charge or discharge due to a circuit feedback path.

***Figure 5**: The waveform V_1 across the capacitor in our oscillator while in repetitive charging/discharging cycles. The switching of the Schmitt trigger's output results in the oscillatory behavior. (The dashed lines demonstrate the charging and discharging cycles if the Schmitt trigger wouldn't have switched its output.)*

Notes:

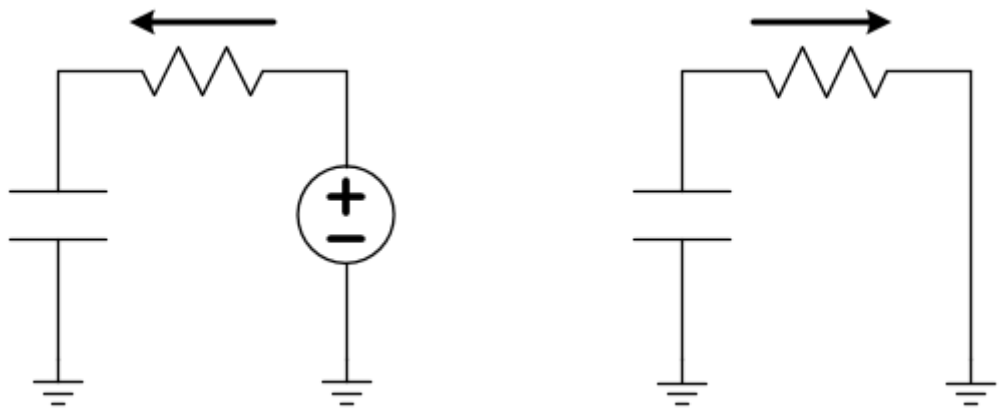

To explain why the capacitor never completely charges or discharges, we need to use a model for the inverter that allows us to simplify the circuit into something we are more familiar with. First, we make use of the fact that the input to the Schmitt trigger draws very little current. In fact, the current flowing into the Schmitt trigger is so small, we model it as an open circuit! This is true whether we are charging or discharging the capacitor.

For the output of the Schmitt trigger, we will need two models. 1) When the input voltage V_1 is small, the output of the Schmitt trigger output is high (near V_{DD}). Therefore, for the charging cycle, the oscillator circuit can be modeled by Figure 6a. 2) When the input voltage is high, the Schmitt trigger output is low (near ground voltage, 0 V) and the oscillator circuit can be modelled by Figure 6b.

(a) *(b)*

***Figure 6**: Charging (a) and discharging (b) schematics for the oscillator circuit after making modeling assumptions for the Schmitt trigger. The arrow shows the direction positive-valued current will flow as the capacitor charges and discharges, respectively.*

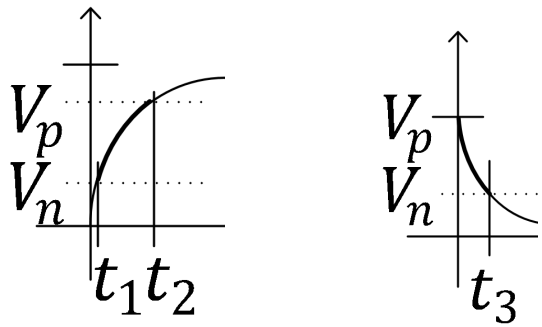

***Figure 7**: Focus on the charging and discharging intervals for a Schmitt-trigger-based oscillator.*

During the charging cycle, the capacitor will asymptotically charge towards V_{DD} V. Of course, it will stop charging at the point that $V_1(t_2) = V_p$ (see Figure 7). We can compute the time required for the charge time $\Delta t = t_2 - t_1$, by substituting the correct parameters and solving the earlier equation for t_2.

$$V_p = (V_n - V_{DD})\left(e^{-\frac{\Delta t}{RC}}\right) + V_{DD}$$

$$\frac{V_p - V_{DD}}{V_n - V_{DD}} = e^{-\frac{\Delta t}{RC}}$$

$\ln(x)$ is the "natural log" of x. We often make use of the fact that $\ln(x) - \ln(y) = \ln\left(\frac{x}{y}\right)$ or that $-\ln(y) = \ln\left(\frac{1}{y}\right)$.

$$\ln\left(\frac{V_p - V_{DD}}{V_n - V_{DD}}\right) = -\frac{\Delta t}{RC}$$

$$t_{charge} = \Delta t = -RC\ln\left(\frac{V_p - V_{DD}}{V_n - V_{DD}}\right) = -RC\ln\left(\frac{V_{DD} - V_p}{V_{DD} - V_n}\right) = +RC\ln\left(\frac{V_{DD} - V_n}{V_{DD} - V_p}\right)$$

The time required to discharge from V_p to V_n can be computed from $V_n = V_p e^{-\frac{t_3}{RC}}$:

$$t_{discharge} = t_3 = RC\ln\left(\frac{V_p}{V_n}\right)$$

Since the capacitor must both charge and discharge in every period of the oscilatory waveform, the period is given by

$$T = t_{charge} + t_{discharge} = RC\ln\left(\frac{(V_{DD} - V_n)V_p}{(V_{DD} - V_p)V_n}\right) = \ln\left(\frac{(1 - 0.4\,)0.6}{(1 - 0.6)0.4}\right) RC = 2 \times \ln\left(\frac{0.6}{0.4}\right) RC = 0.81\,RC$$

and the frequency of oscillation is given by

$$f = \frac{1}{T} = \frac{1}{0.81\,RC}$$

Notes:

Notes:

Name:_____ UIN: | | | | | | | | | Section AB/BB: |

The Relaxation Oscillator

Question 1: Use the datasheet to argue that the positive-going threshold voltage may be given by $V_p \approx 0.6\ V_{DD}$ for power supply voltages of V_{DD} between 5 and 10 volts. What part of the data sheet are you using?

Question 2: Use the datasheet to argue that the negative-going threshold voltage may be given by $V_n \approx 0.4\ V_{DD}$ for power supply voltages of V_{DD} between 5 and 10 volts. What part of the data sheet are you using?

Question 3: Set up your own laboratory experiment on the Schmitt trigger to improve the approximations $V_p \approx 0.6\ V_{DD}$ and $V_n \approx 0.4\ V_{DD}$. Describe your experiment using circuit schematics and explain how you found V_p and V_n. Hint: you will need a powered Schmitt trigger, a potentiometer, and the oscilloscope.

Notes:

Question 4:

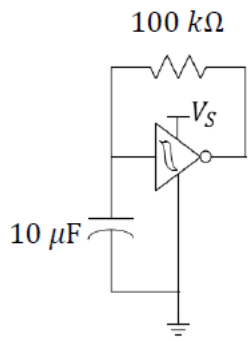

Build the oscillator shown in the schematic below. Capture a screenshot of the oscilloscope view of the voltage across the capacitor (like Figure 5, to include in this report).

Question 5: From your oscilloscope measurement, record the capacitor's highest and lowest voltage values. Compare them to your values of V_n and V_p in the previous question and explain why they should be the same.

Question 6: Does the equation-predicted frequency match the frequency you found in the circuit above? Discuss any reasons there may be deviations.